Gingerbread Doubles

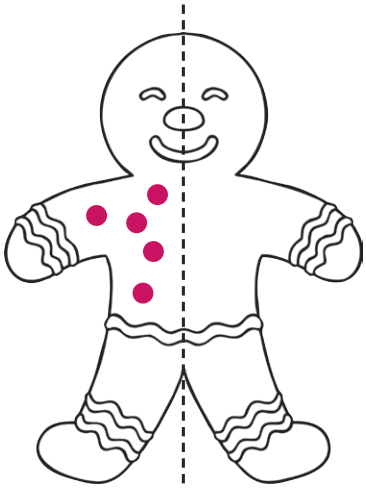

Double 5 is _____

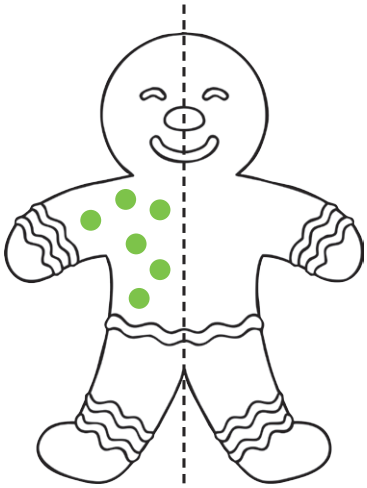

Double 6 is _____

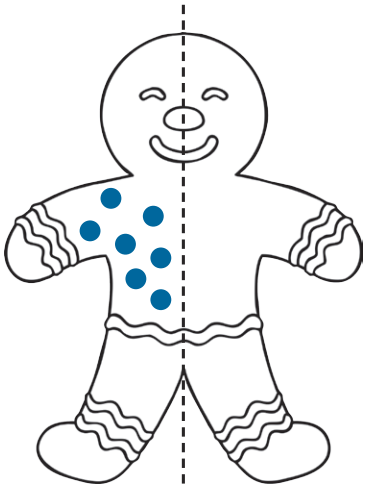

Double 7 is _____

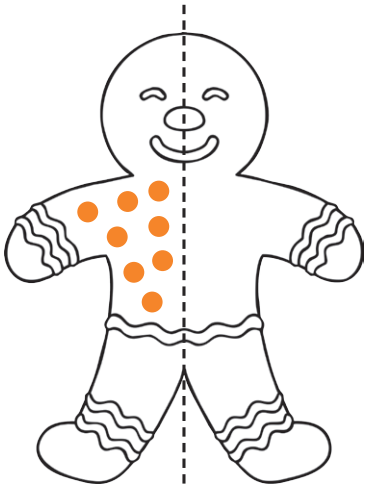

Double 8 is _____

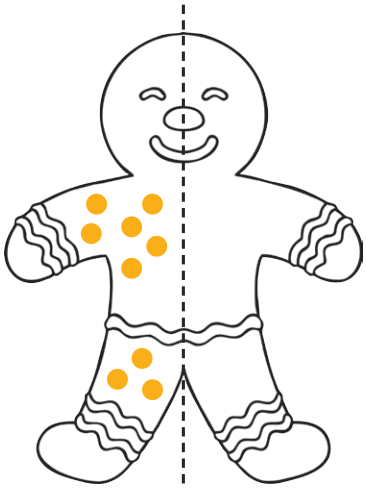

Double 9 is _____

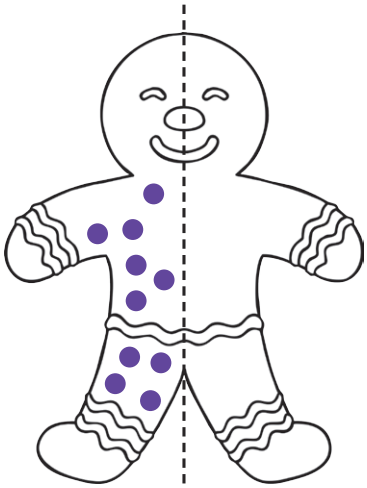

Double 10 is _____