Add and subtract mass

1

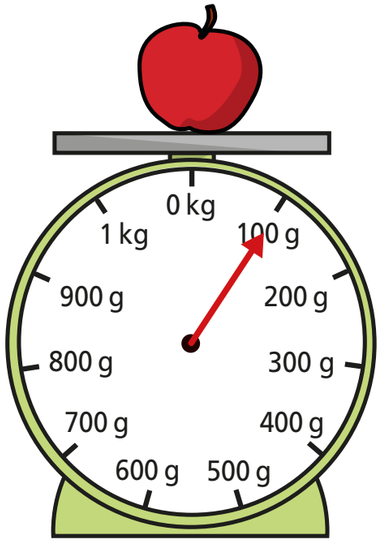

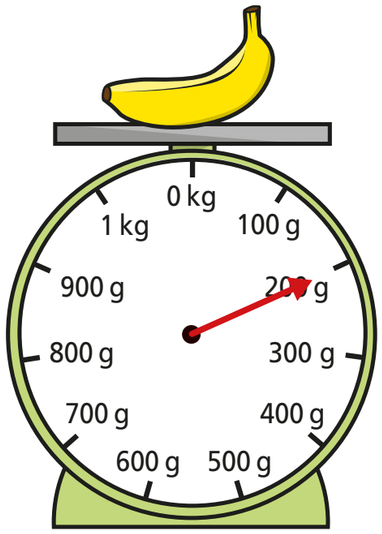

Teddy is measuring the weight of some fruit.

a) What is the weight of the apple? 100 g

b) What is the weight of the banana? 200 g

c) Teddy puts both pieces of fruit on the same scale.
What is the total weight of the apple and the banana? 300 g

2

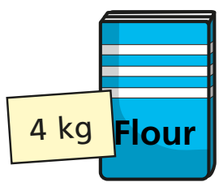

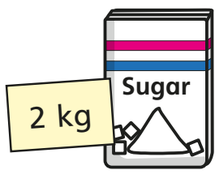

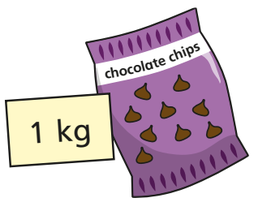

Alex is measuring the weight of some ingredients.

What is the total weight of the ingredients? 7 kg

3

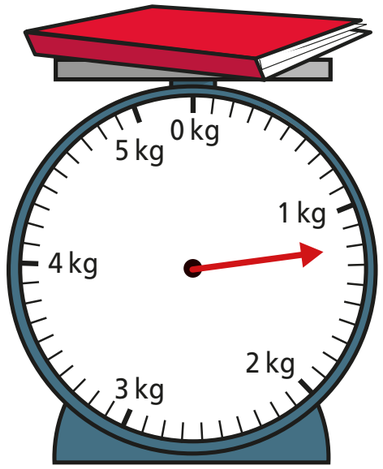

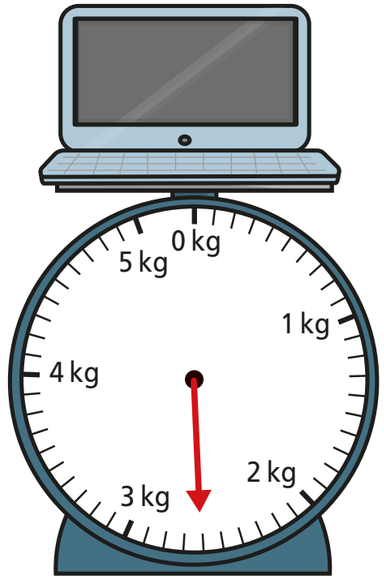

Ron is measuring the mass of some objects in the classroom.

Ron puts both objects on the same scale.

What is the total mass of the objects?

3 kg and 800 g

4

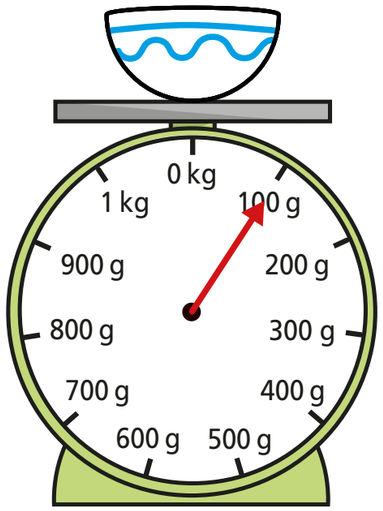

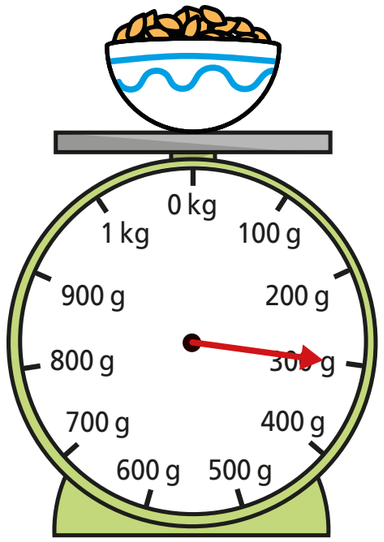

Aisha is weighing out some cereal.

First she puts the bowl on the scales. Then she pours out some cereal.

What is the weight of the **cereal** in the bowl? 200 g

© White Rose Maths 2020

5 A dog weighs 8 kg and 200 g when it is 8 weeks old.

The same dog weighs 12 kg and 900 g when it is 12 weeks old.

What is the difference in the dog's weight between 8 and 12 weeks?

[4] kg and [700] g

6 The mass of a tin is 450 g.

The mass of a book is 300 g.

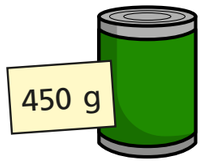

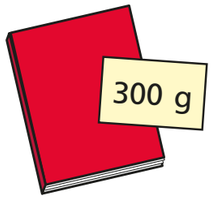

Draw books on the scales to balance the tins.

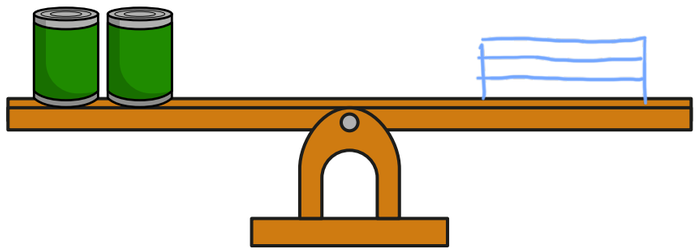

7 Complete the number sentences.

a) 1 kg 250 g + 5 kg 300 g = [6] kg [550] g

b) 3 kg 450 g + 8 kg 120 g = [11] kg [570] g

c) 15 kg 960 g – 11 kg 270 g = [4] kg [690] g

d) 36 kg 317 g – 21 kg 199 g = [15] kg [118] g

e) 1 kg – [800] g = 200 g

8

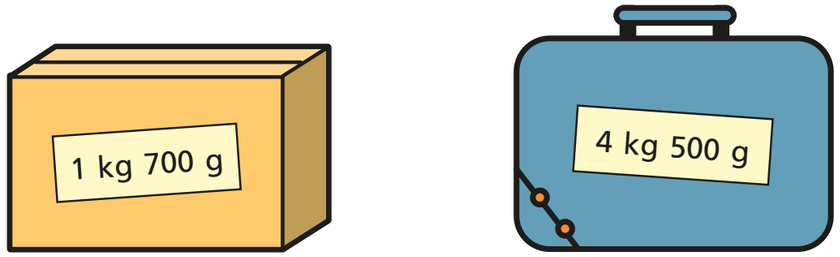

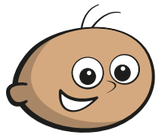

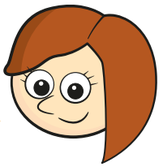

Tommy and Rosie are working out the total weight of the box and the suitcase.

The total weight is 5 kg and 1,200 g.

Tommy

The total weight is 6 kg and 200 g.

Rosie

Who is correct? Both

Talk about it with a partner.

© White Rose Maths 2020